Doubles to 20

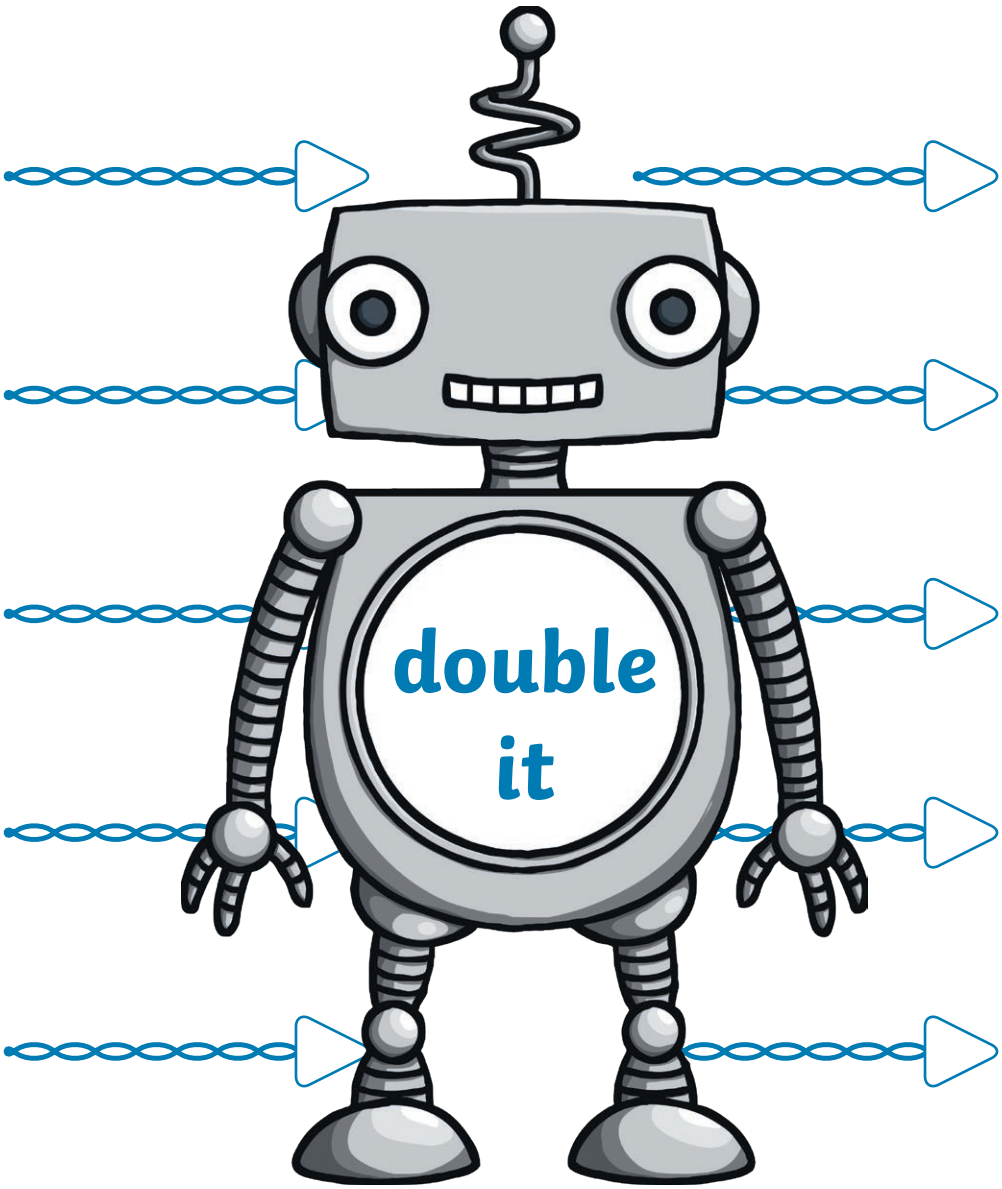

Double the numbers below using the robot, write the number that will come out.

4	_____
5	_____
10	_____
3	_____
6	_____

Answer the questions below.

1. Double 9 _____
2. Double 1 _____
3. Double 7 _____
4. Double 8 _____
5.

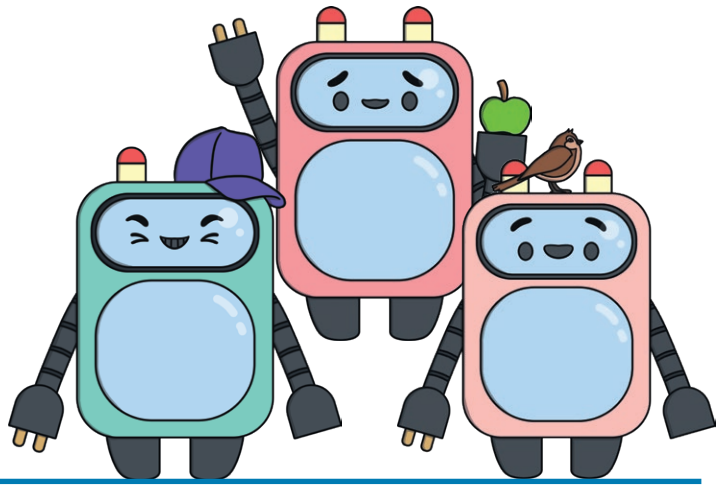

Double 2 _____

Doubles to 20 Answers

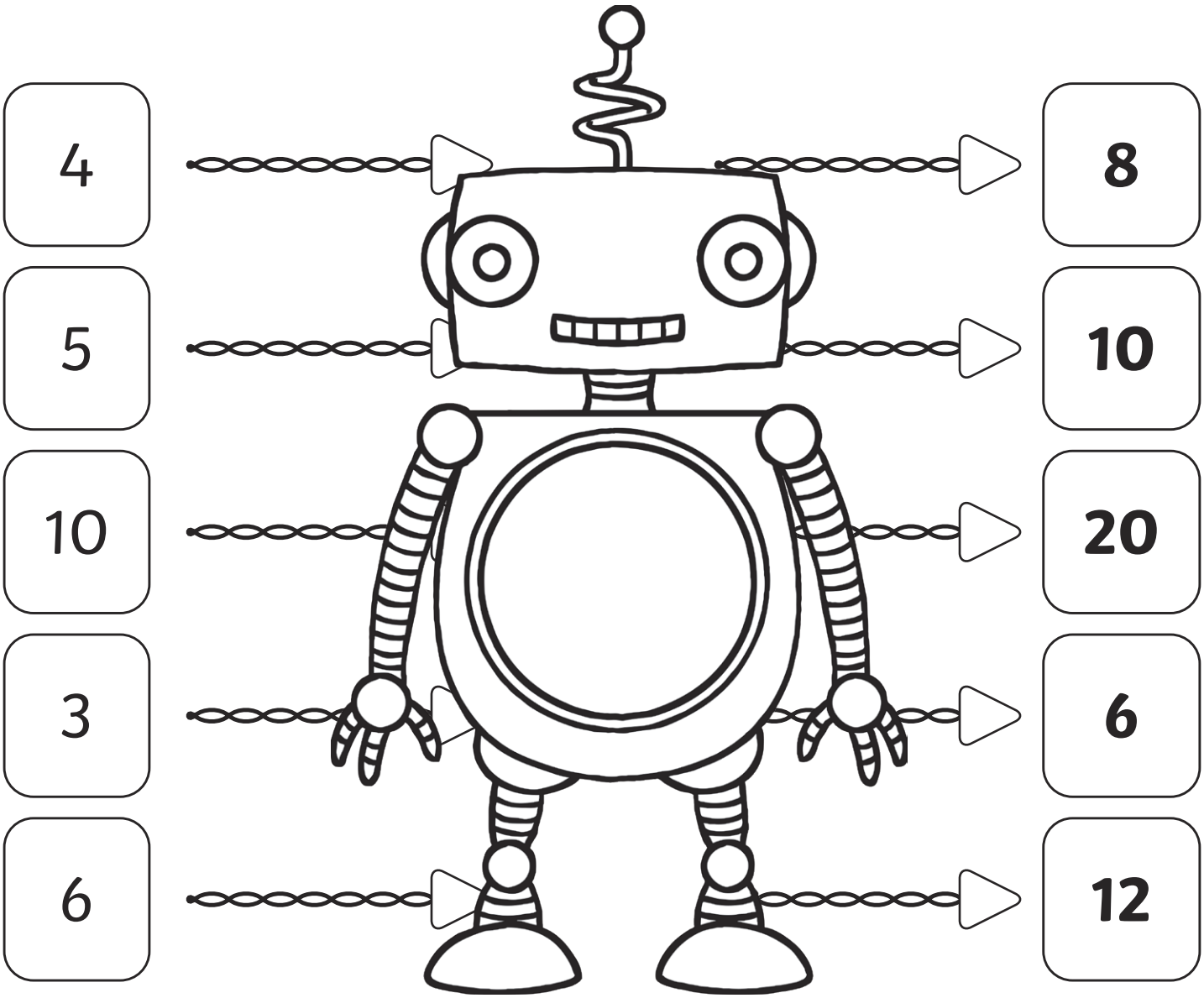

Answer the questions below.

1. Double 9 **18**
2. Double 1 **2**
3. Double 7 **14**
4. Double 8 **16**
5. Double 2 **4**